Name

MY Homework

Lesson 4
Hands On: Model Decimals and Fractions

Homework Helper

eHelp Need help? connectED.mcgraw-hill.com

Write 0.7 as a fraction with a denominator of 10.

1 Write the decimal in the place-value chart.

Ones	Tenths	Hundredths
0 .	7	

0.7 means *seven tenths*

2 Use a grid to represent seven tenths.

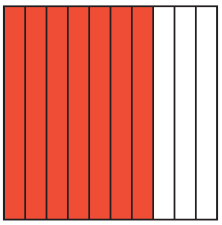

The model shows seven of the ten equal parts are shaded.

3 Write a fraction.

$\frac{7}{10}$

7 ← number of shaded parts

10 ← total number of parts

Think of *seven tenths* as $\frac{7}{10}$.

So, $0.7 = \frac{7}{10}$.

Check

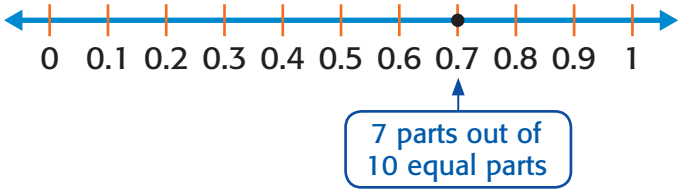

The number line shows that 0.7 is 7 out of 10 or $\frac{7}{10}$.

Copyright © The McGraw-Hill Companies, Inc.

Practice

Write each decimal as a fraction with a denominator of 10. Shade the grid.

1. 0.1 = _____

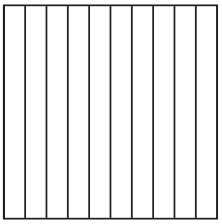

2. 0.3 = _____

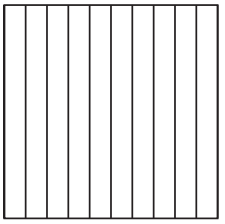

3. 0.9 = _____

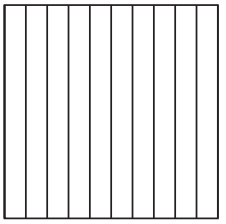

Write each decimal as a fraction with a denominator of 100. Shade the grid.

4.

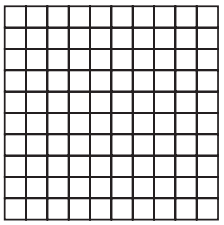

0.17 = _____

5.

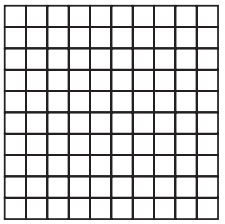

0.24 = _____

6.

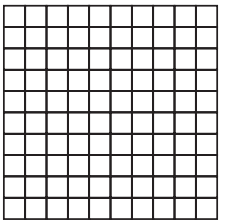

0.88 = _____

Real World Problem Solving

Mathematical PRACTICE 4 **Model Math** **For Exercises 7–9, refer to the table that shows the part of pets that Josiah's family has for each type of pet.**

Type of Pet	Part
Cat	0.2
Dog	0.1
Rabbit	0.2
Fish	0.4
Reptile	0.1

7. Write the part of pets that are cats as a fraction with a denominator of 10.

_____

8. Write the part of pets that are fish as a fraction with a denominator of 10.

_____

9. Write the part of pets that are fish as a fraction with a denominator of 100.

_____

Copyright © The McGraw-Hill Companies, Inc.